Name: _____ Date: _____

1.) Give an example of a unit fraction.

2.) Give an example of a non-unit fraction.

3.) How much pizza are you sharing?

Write as many comparison statements as you can using your answer for number 3.