Name: _____ Date: _____

Circles and Unit Fractions

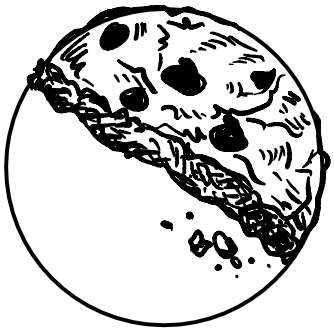

Portion of Circle	Fraction	Portion of Circle	Fraction
Portion of Circle	Fraction	Portion of Circle	Fraction

Portion of Circle	Fraction	Portion of Circle	Fraction
Portion of Circle	Fraction	Portion of Circle	Fraction

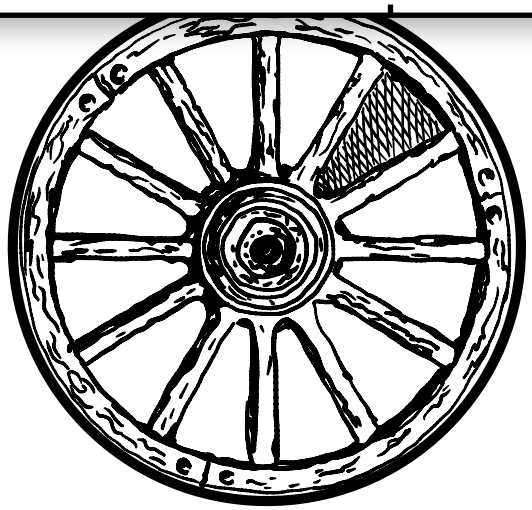

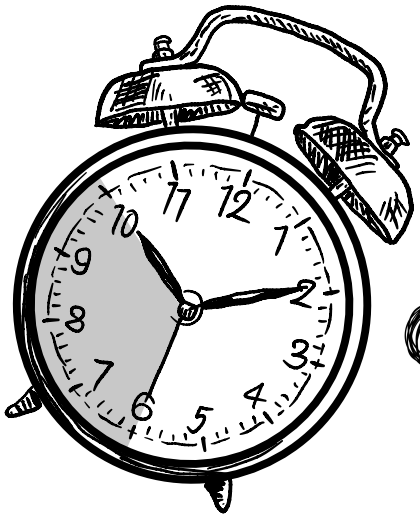