Name: _____ Date: _____

Graph $\frac{1}{2}$ on the number line.

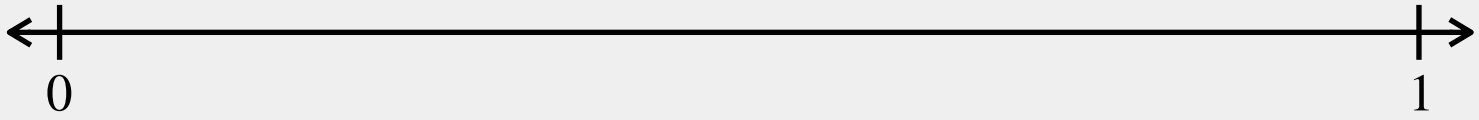

Graph $\frac{2}{2}$ on the number line.

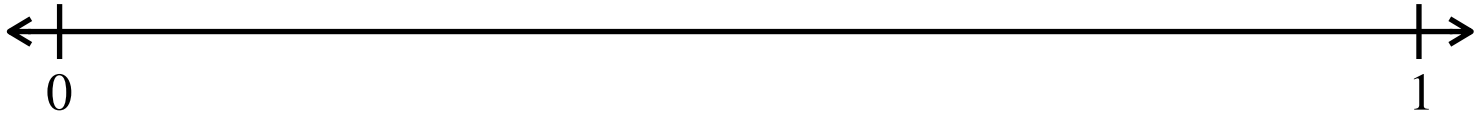

Graph $\frac{1}{4}$ on the number line.

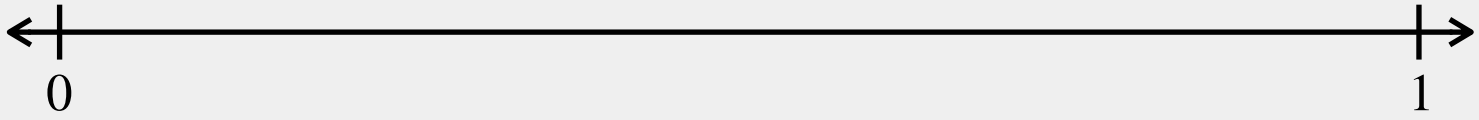

Graph $\frac{2}{4}$ on the number line.

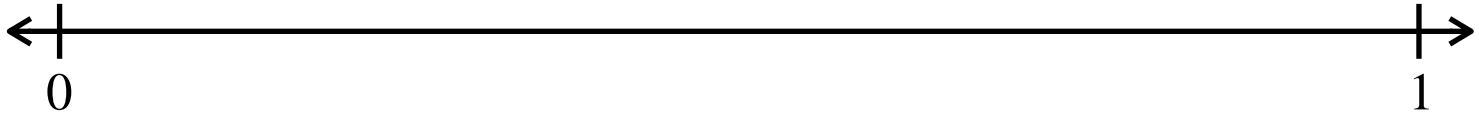

Graph $\frac{3}{4}$ on the number line.

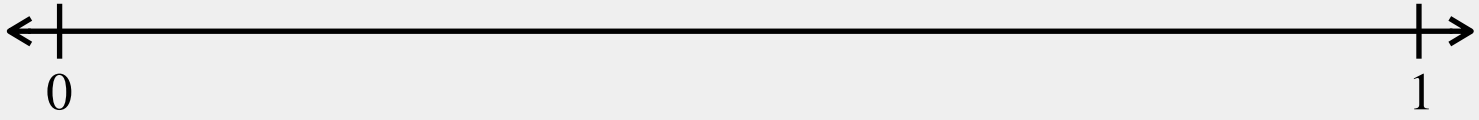

Graph $\frac{1}{5}$ on the number line.

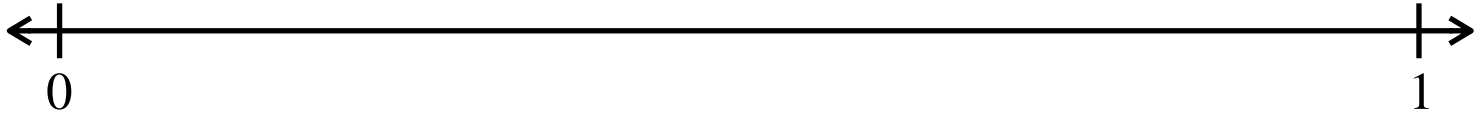

Graph $\frac{3}{5}$ on the number line.

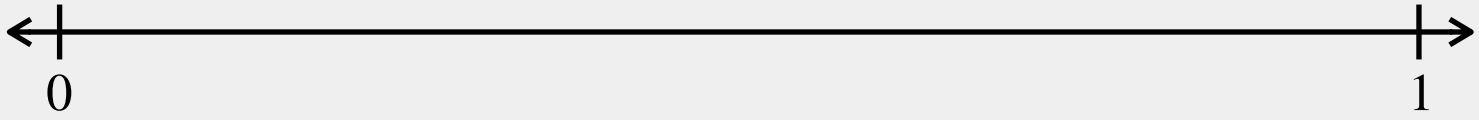

Name: _____ Date: _____

Graph $\frac{4}{5}$ on the number line.

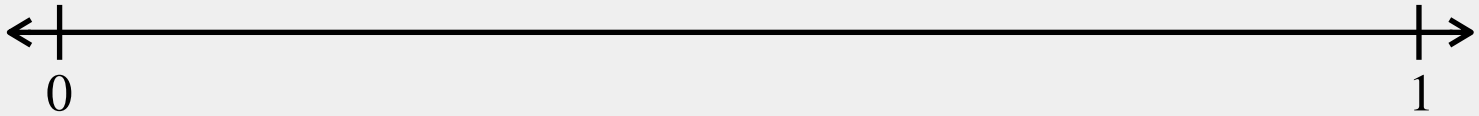

Graph $\frac{4}{6}$ on the number line.

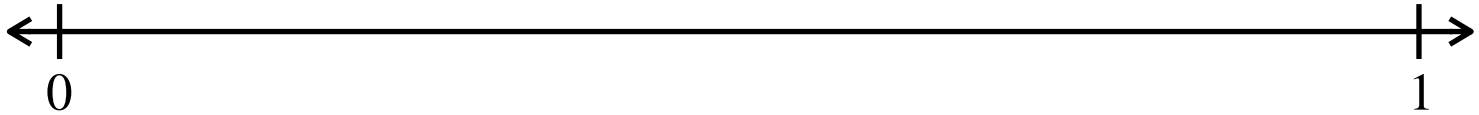

Graph $\frac{3}{6}$ on the number line.

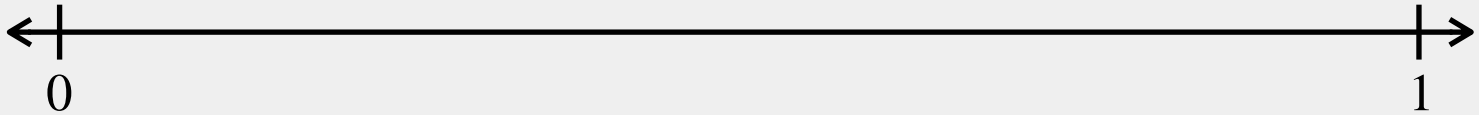

Graph $\frac{3}{8}$ on the number line.

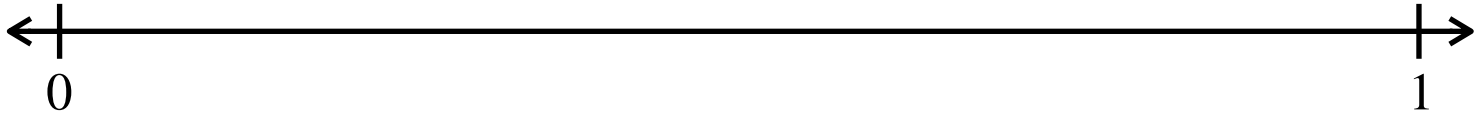

Graph $\frac{4}{8}$ on the number line.

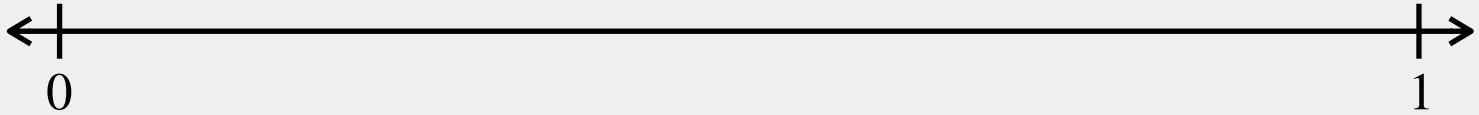

Graph $\frac{6}{8}$ on the number line.

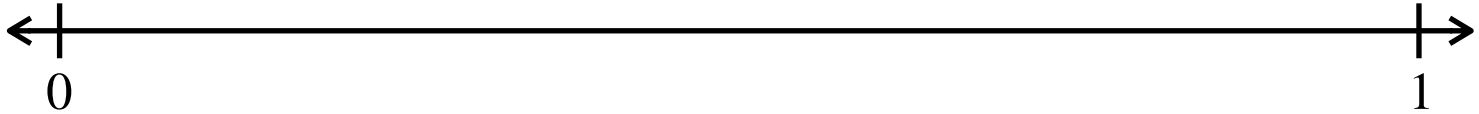

Graph $\frac{2}{8}$ on the number line.

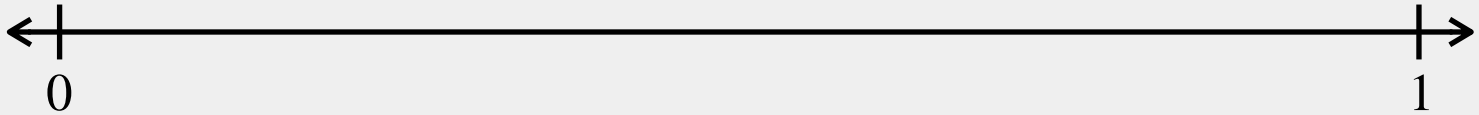